Fraction unitaire d'un Entier sur une Droite Numérique Nom:

**Utilisez la droite numérique pour résoudre chaque problème. Le premier est résolu.**

**1)**

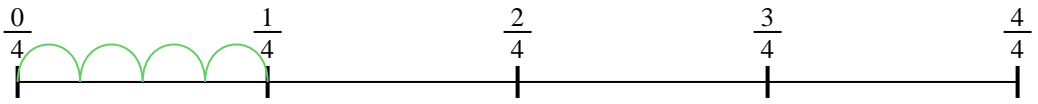

$\frac{1}{4} \div 4$

**2)**

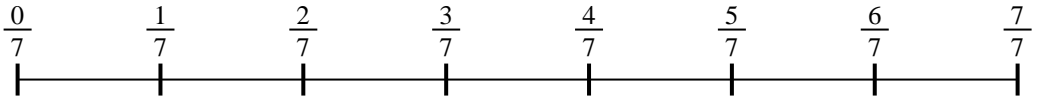

$\frac{1}{7} \div 6$

**3)**

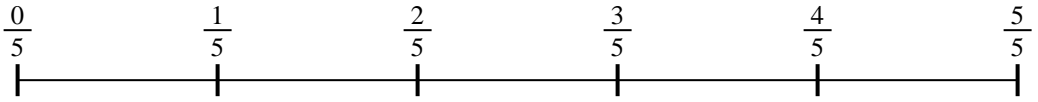

$\frac{1}{5} \div 5$

**4)**

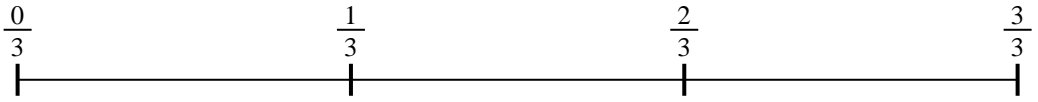

$\frac{1}{3} \div 3$

**5)**

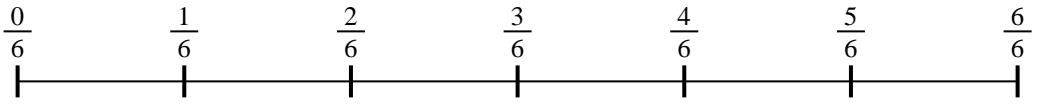

$\frac{1}{6} \div 6$

**6)**

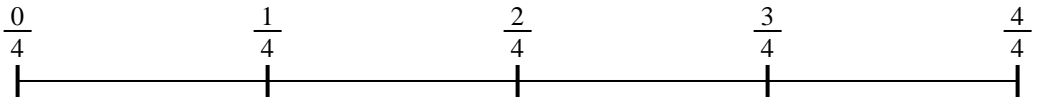

$\frac{1}{4} \div 5$

**7)**

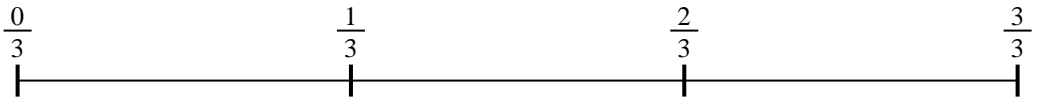

$\frac{1}{3} \div 6$

**8)**

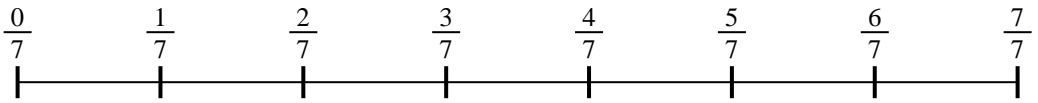

$\frac{1}{7} \div 2$

**9)**

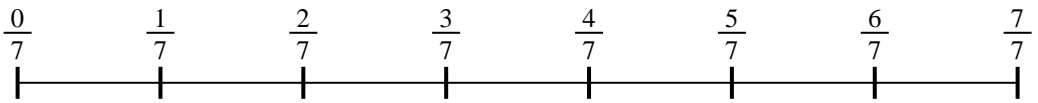

$\frac{1}{7} \div 3$

**Réponses**

1. _____
2. _____
3. _____
4. _____
5. _____
6. _____
7. _____
8. _____
9. _____



| 1-9 | 89 | 78 | 67 | 56 | 44 | 33 | 22 | 11 | 0 |
|---|---|---|---|---|---|---|---|---|---|

Fraction unitaire d'un Entier sur une Droite Numérique Nom: **Clé**

**Utilisez la droite numérique pour résoudre chaque problème. Le premier est résolu.**

**1)**

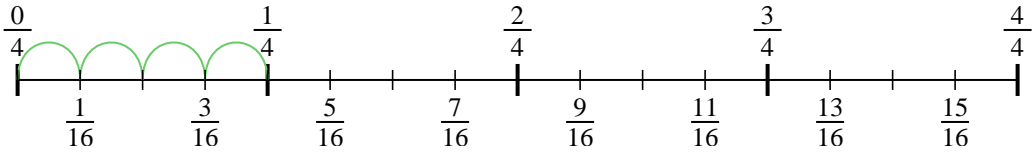

$\frac{1}{4} \div 4$

**2)**

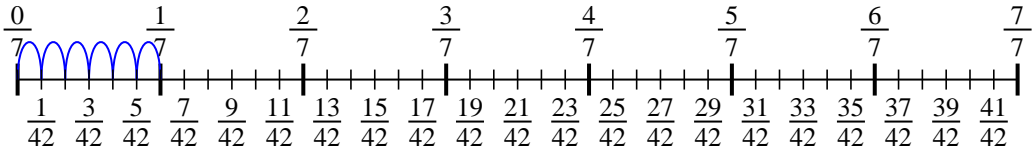

$\frac{1}{7} \div 6$

**3)**

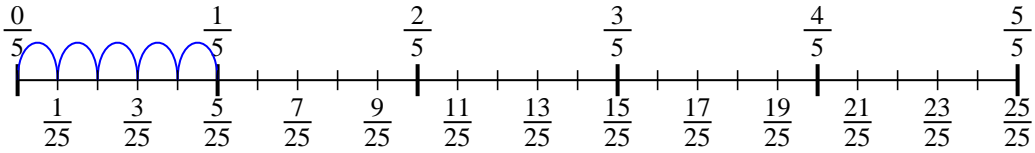

$\frac{1}{5} \div 5$

**4)**

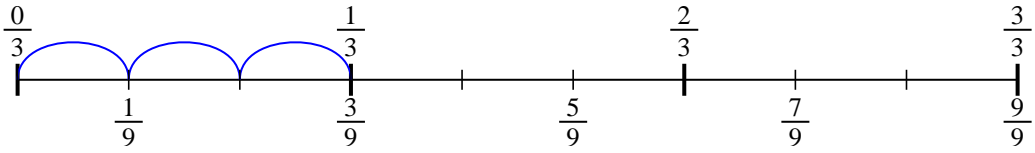

$\frac{1}{3} \div 3$

**5)**

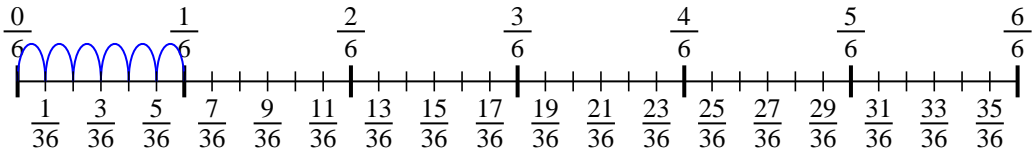

$\frac{1}{6} \div 6$

**6)**

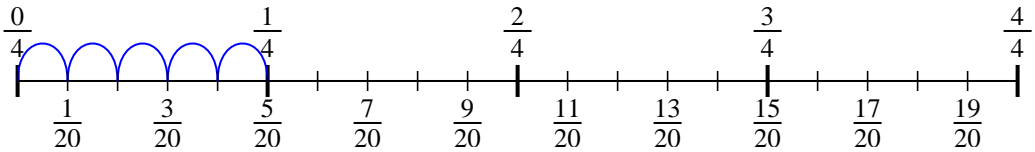

$\frac{1}{4} \div 5$

**7)**

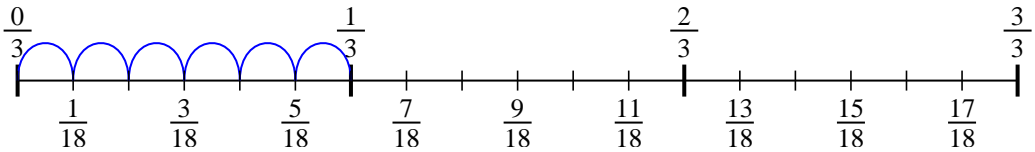

$\frac{1}{3} \div 6$

**8)**

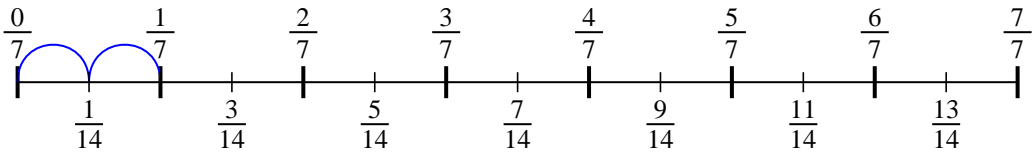

$\frac{1}{7} \div 2$

**9)**

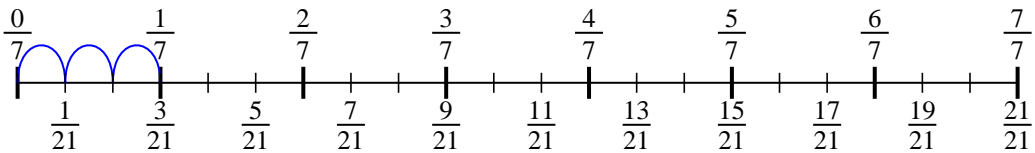

$\frac{1}{7} \div 3$

**Réponses**

1. $\frac{1}{16}$
2. $\frac{1}{42}$
3. $\frac{1}{25}$
4. $\frac{1}{9}$
5. $\frac{1}{36}$
6. $\frac{1}{20}$
7. $\frac{1}{18}$
8. $\frac{1}{14}$
9. $\frac{1}{21}$



| 1-9 | 89 | 78 | 67 | 56 | 44 | 33 | 22 | 11 | 0 |
|---|---|---|---|---|---|---|---|---|---|

Fraction unitaire d'un Entier sur une Droite Numérique Nom:

**Utilisez la droite numérique pour résoudre chaque problème. Le premier est résolu.**

| | | | |
|---|---|---|---|
| $1/42$ | $1/20$ | $1/14$ | $1/21$ |
| $1/36$ | $1/25$ | $1/16$ | $1/9$ |
| $1/18$ | | | |

**1)**

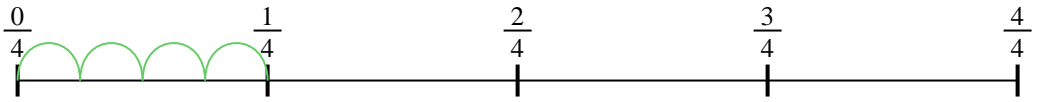

$1/4 \div 4$

**2)**

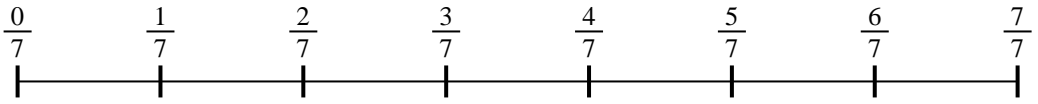

$1/7 \div 6$

**3)**

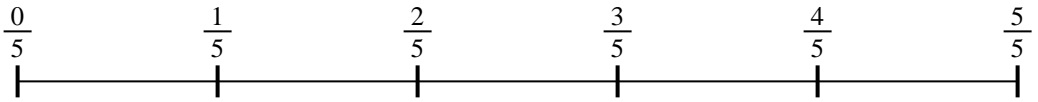

$1/5 \div 5$

**4)**

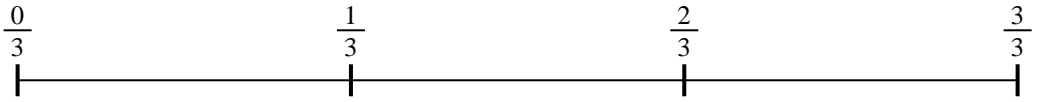

$1/3 \div 3$

**5)**

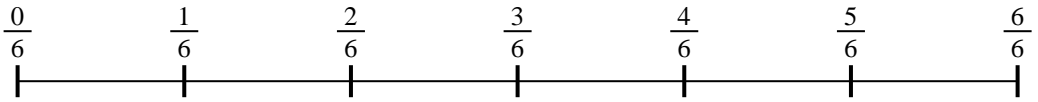

$1/6 \div 6$

**6)**

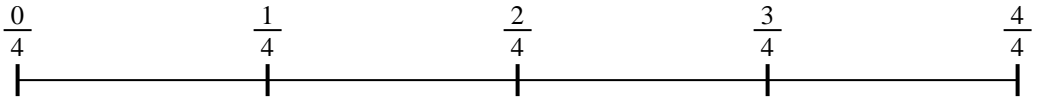

$1/4 \div 5$

**7)**

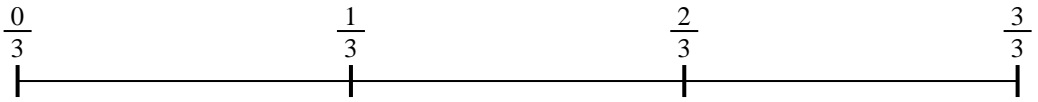

$1/3 \div 6$

**8)**

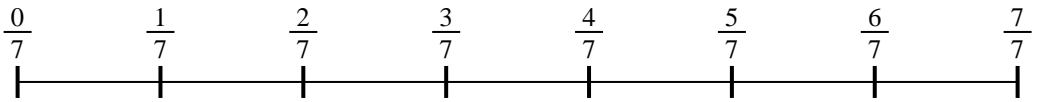

$1/7 \div 2$

**9)**

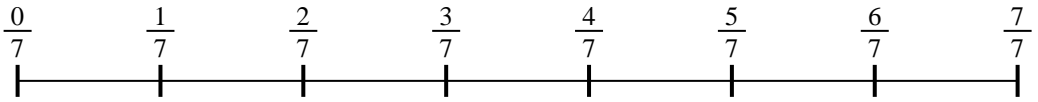

$1/7 \div 3$

**Réponses**

1. _____
2. _____
3. _____
4. _____
5. _____
6. _____
7. _____
8. _____
9. _____



| 1-9 | 89 | 78 | 67 | 56 | 44 | 33 | 22 | 11 | 0 |
|---|---|---|---|---|---|---|---|---|---|