Compléter les Droites Numériques Nom:

Remplissez les blancs sur une droite numérique. Les incréments sont de 1.

1)

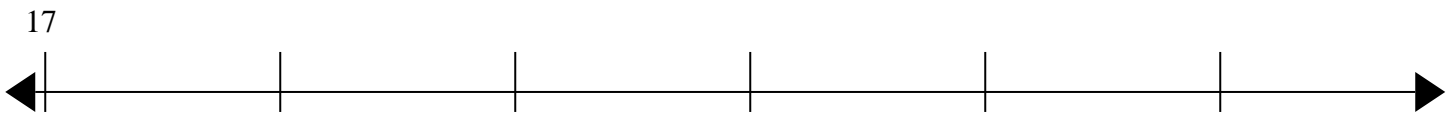

2)

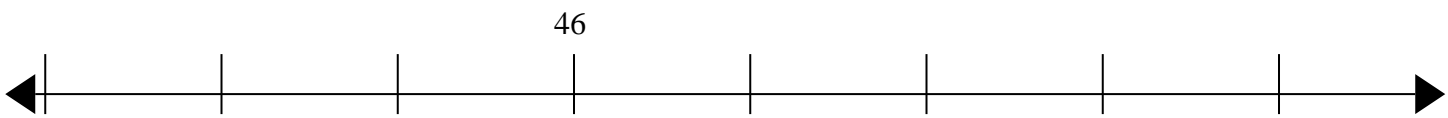

3)

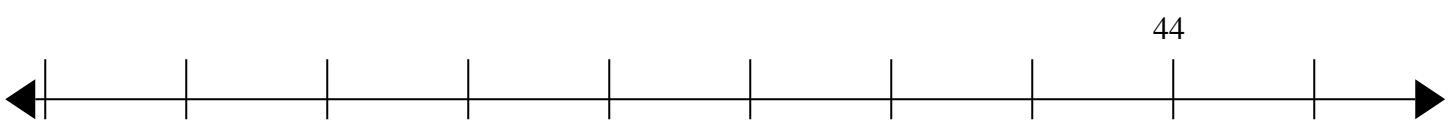

4)

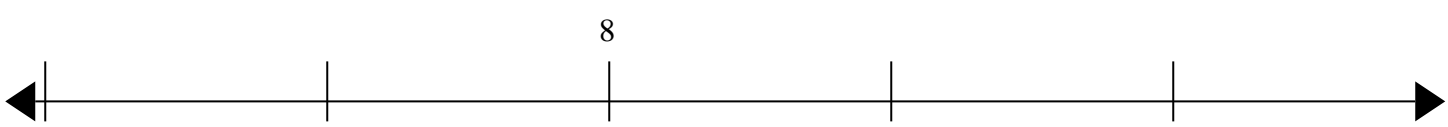

5)

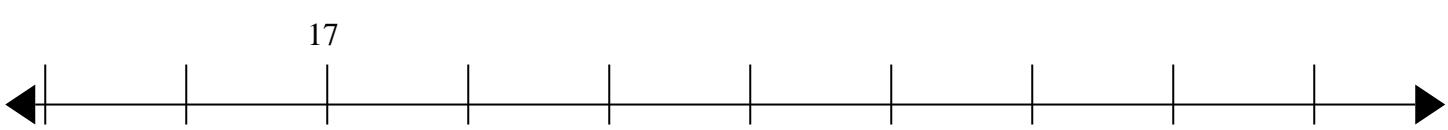

6)

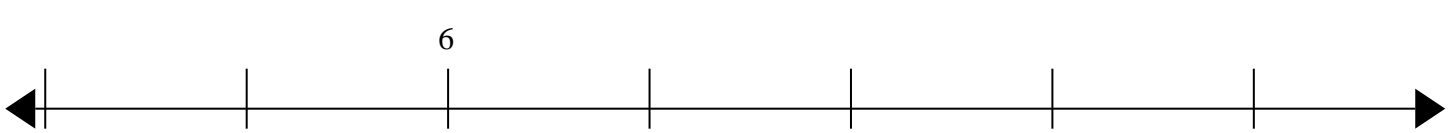

7)

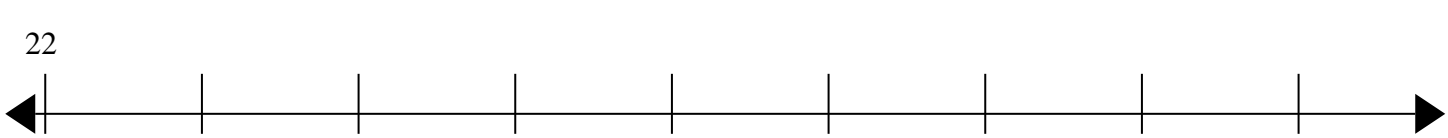

8)

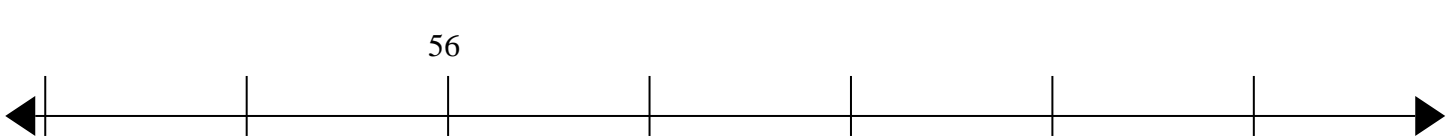

9)

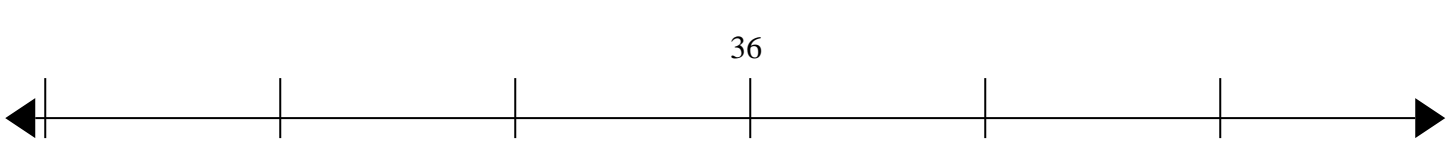

10)

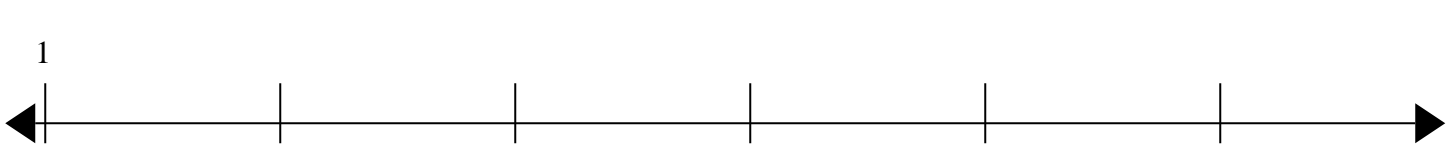

1-10	90	80	70	60	50	40	30	20	10	0

Compléter les Droites Numériques Nom: **Clé**

Remplissez les blancs sur une droite numérique. Les incréments sont de 1.

1) 17 18 19 20 21 22

2) 43 44 45 46 47 48 49 50

3) 36 37 38 39 40 41 42 43 44 45

4) 6 7 8 9 10

5) 15 16 17 18 19 20 21 22 23 24

6) 4 5 6 7 8 9 10

7) 22 23 24 25 26 27 28 29 30

8) 54 55 56 57 58 59 60

9) 33 34 35 36 37 38

10) 1 2 3 4 5 6

1-10	90	80	70	60	50	40	30	20	10	0